2017

AP® CollegeBoard

AP Biology

Sample Student Responses and Scoring Commentary

Inside:

- ☑ Free Response Question 6
- ☑ Scoring Guideline
- ☑ Student Samples
- ☑ Scoring Commentary

© 2017 The College Board. College Board, Advanced Placement Program, AP, AP Central, and the acorn logo are registered trademarks of the College Board. Visit the College Board on the Web: www.collegeboard.org.

AP Central is the official online home for the AP Program: apcentral.collegeboard.org

Question 6

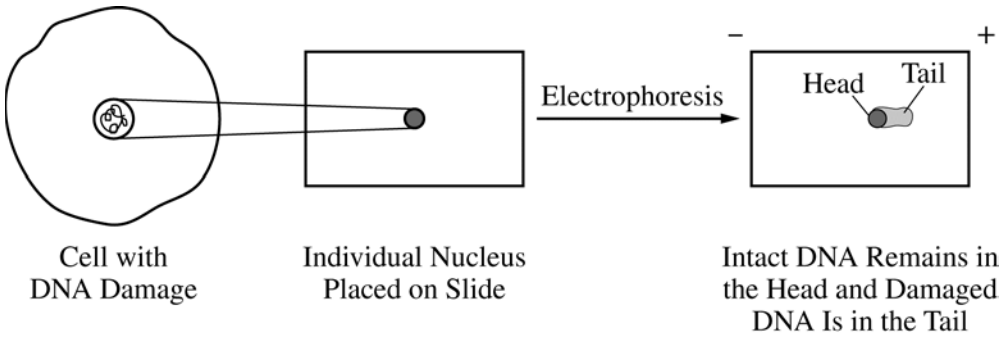

Figure 1. Comet assay to detect double-stranded breaks in DNA

A comet assay is a technique used to determine the amount of double-strand breaks in DNA (DNA damage) in cells. The nucleus of an individual cell is placed on a microscope slide coated with an agarose gel. An electric current is applied to the gel that causes DNA to move (electrophoresis), and the DNA is stained with a fluorescent dye. When viewed using a microscope, undamaged DNA from the nucleus appears as a round shape (the head), and the fragments of damaged DNA extend out from the head (the tail). The length of the tail corresponds to the amount of the damage in the DNA (see Figure 1).

(a) To explain the movement of DNA fragments in the comet assay, **identify** one property of DNA and **provide reasoning** to support how the property contributes to the movement during the comet assay technique. **(2 points; both points must be earned from the same row.)**

Identification (1 point)	**Reasoning (1 point)**
DNA has a (negative) charge.	DNA moves toward the positive/oppositely charged pole.
DNA can be different sizes.	(Different size DNA fragments) move at different rates.

(b) In a different experiment, cells are treated with a chemical mutagen that causes only nucleotide substitutions in DNA. **Predict** the likely results of a comet assay for this treatment. **(1 point)**

Prediction (1 point)

- Head (only) OR (head with) no tail.
- Tail will be shorter than a cell with double-stranded breaks in DNA.

© 2017 The College Board.
Visit the College Board on the Web: www.collegeboard.org.

6 A,

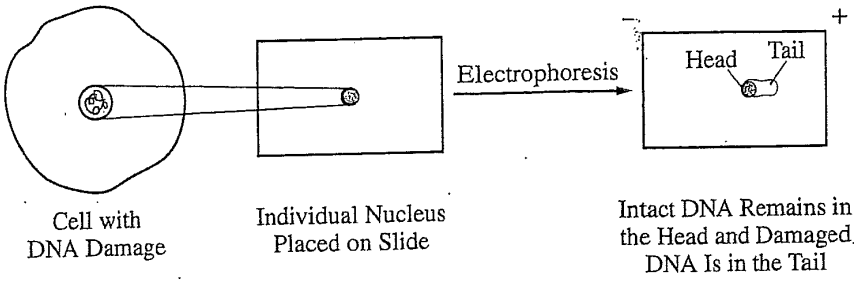

Figure 1. Comet assay to detect double-stranded breaks in DNA

6. A comet assay is a technique used to determine the amount of double-strand breaks in DNA (DNA damage) in cells. The nucleus of an individual cell is placed on a microscope slide coated with an agarose gel. An electric current is applied to the gel that causes DNA to move (electrophoresis), and the DNA is stained with a fluorescent dye. When viewed using a microscope, undamaged DNA from the nucleus appears as a round shape (the head), and the fragments of damaged DNA extend out from the head (the tail). The length of the tail corresponds to the amount of the damage in the DNA (see Figure 1).

   (a) To explain the movement of DNA fragments in the comet assay, **identify** one property of DNA and **provide reasoning** to support how the property contributes to the movement during the comet assay technique.

   (b) In a different experiment, cells are treated with a chemical mutagen that causes only nucleotide substitutions in DNA. **Predict** the likely results of a comet assay for this treatment.

PAGE FOR ANSWERING QUESTION 6

a) DNA is negative, therefore when applying an electric current, DNA will move towards a positive charge. Smaller pieces of DNA move through the agarose gel more easily than larger pieces, which is why the smaller, damaged fragments of DNA are drawn out more towards the positive charge (the tail)

b). All of the DNA will remain in the head (nucleus) because with only nucleotide substitutions, there won't be any damaged fragments to travel outside

Unauthorized copying or reuse of any part of this page is illegal.

GO ON TO THE NEXT PAGE.

© 2017 The College Board.
Visit the College Board on the Web: www.collegeboard.org.

6A2

ADDITIONAL PAGE FOR ANSWERING QUESTION 6

as a tail. The nucleotide substitutions will allow the DNA to remain intact, just mutated.

GO ON TO THE NEXT PAGE.

© 2017 The College Board.
Visit the College Board on the Web: www.collegeboard.org.

6B,

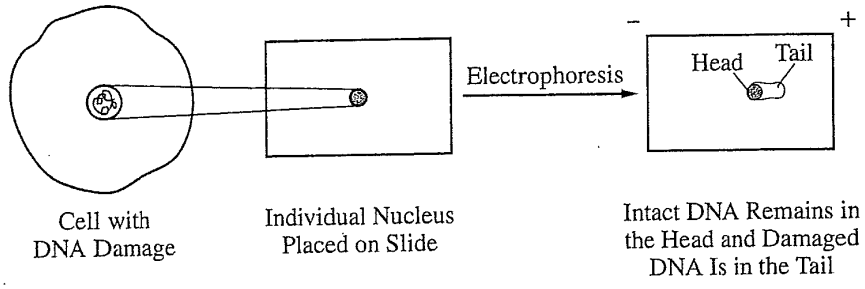

Figure 1. Comet assay to detect double-stranded breaks in DNA

6. A comet assay is a technique used to determine the amount of double-strand breaks in DNA (DNA damage) in cells. The nucleus of an individual cell is placed on a microscope slide coated with an agarose gel. An electric current is applied to the gel that causes DNA to move (electrophoresis), and the DNA is stained with a fluorescent dye. When viewed using a microscope, undamaged DNA from the nucleus appears as a round shape (the head), and the fragments of damaged DNA extend out from the head (the tail). The length of the tail corresponds to the amount of the damage in the DNA (see Figure 1).

   (a) To explain the movement of DNA fragments in the comet assay, **identify** one property of DNA and **provide reasoning** to support how the property contributes to the movement during the comet assay technique.

   (b) In a different experiment, cells are treated with a chemical mutagen that causes only nucleotide substitutions in DNA. **Predict** the likely results of a comet assay for this treatment.

PAGE FOR ANSWERING QUESTION 6

6a) DNA fragments are negatively charged and so will move towards the positively charged area of the slide to create a "tail".

b) In this case, the comet assay will be longer, as ~~not all~~ most of the substitutions will ~~be over~~ be in damaged areas, and without the proper enzymes, these nucleotides will not be properly bonded to the DNA strand. It could even cause further fragmentation.

Unauthorized copying or reuse of any part of this page is illegal.

GO ON TO THE NEXT PAGE.

© 2017 The College Board.
Visit the College Board on the Web: www.collegeboard.org.

6C1

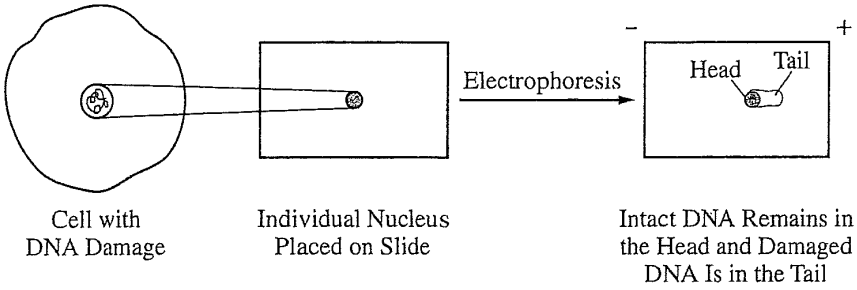

Figure 1. Comet assay to detect double-stranded breaks in DNA

6. A comet assay is a technique used to determine the amount of double-strand breaks in DNA (DNA damage) in cells. The nucleus of an individual cell is placed on a microscope slide coated with an agarose gel. An electric current is applied to the gel that causes DNA to move (electrophoresis), and the DNA is stained with a fluorescent dye. When viewed using a microscope, undamaged DNA from the nucleus appears as a round shape (the head), and the fragments of damaged DNA extend out from the head (the tail). The length of the tail corresponds to the amount of the damage in the DNA (see Figure 1).

   (a) To explain the movement of DNA fragments in the comet assay, **identify** one property of DNA and **provide reasoning** to support how the property contributes to the movement during the comet assay technique.

   (b) In a different experiment, cells are treated with a chemical mutagen that causes only nucleotide substitutions in DNA. **Predict** the likely results of a comet assay for this treatment.

PAGE FOR ANSWERING QUESTION 6

a) One property of DNA that explains the movement of DNA fragments in the comet assay is that it ~~has the genes~~ ~~which~~ is able to come apart from its double helix structure which allows the damaged part of the DNA to move to the tail during the comet assay technique.

b) The likely results of a comet assay for the treatment causing only nucleotide substitutions is that the DNA will remain all in the head.

Unauthorized copying or reuse of any part of this page is illegal.

GO ON TO THE NEXT PAGE.

© 2017 The College Board.
Visit the College Board on the Web: www.collegeboard.org.

Question 6

Overview

This question focused on the analysis of DNA using a comet assay. Students were presented with a diagram demonstrating the results of a comet assay in a cell with DNA damage and a written description of the assay. Students were asked to identify one property of DNA and to provide reasoning to support how this property contributed to the movement of DNA in the comet assay. Students were also asked to predict the results of a comet assay in an experiment in which cells were treated with a mutagen that causes only nucleotide substitutions.

Sample: 6A
Score: 3

The response earned 1 point in part (a) for identifying the property of DNA as being negative. The response earned 1 point in part (a) for providing the reasoning that DNA will move toward a positive charge. The response earned 1 point in part (b) for predicting that all of the DNA will remain in the head. The response could have earned 1 point for predicting that there won't be a tail, but the point had already been earned.

Sample: 6B
Score: 2

The response earned 1 point in part (a) for identifying the property of DNA as being negatively charged. The response earned 1 point in part (a) for providing the reasoning that DNA moves toward the positive end.

Sample: 6C
Score: 1

The response earned 1 point in part (b) for predicting that the results of the comet assay would remain all in the head.

© 2017 The College Board.
Visit the College Board on the Web: www.collegeboard.org.